SK CATHOLIC ENGLISH
MATHEMATICS YEAR 3

PdPR Week 23
Monday 12th July 2021

PERCENTAGES
Recognise Percentages

Prepared by Cikgu Hamisah

LIVEWORKSHEETS

Watch the Video Lesson below.

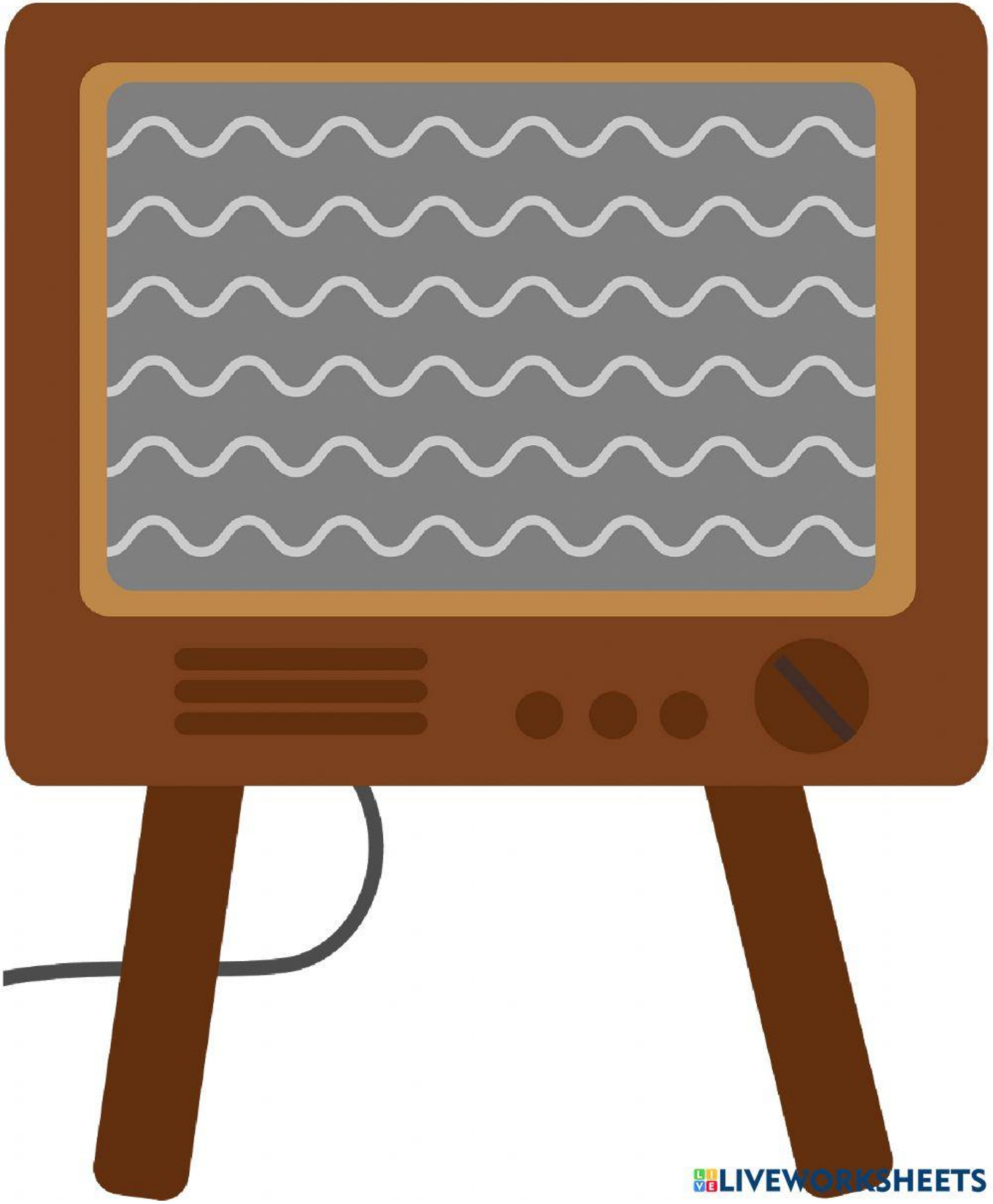

LIVEWORKSHEETS

Activity 1

1

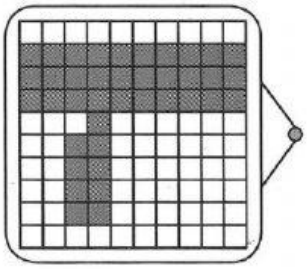

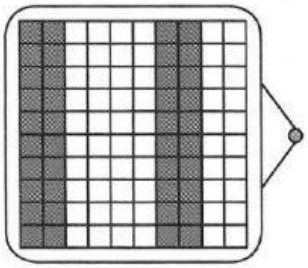

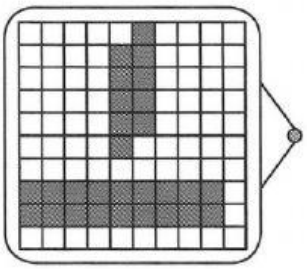

Match.

28%

forty percent

39%

twenty-eight percent

40%

thirty-nine percent

2 Complete these.

a	10%	ten percent	$\frac{10}{100}$
b	70%		
c	$\frac{15}{100}$	fifteen percent	15%
d	$\frac{63}{100}$		

LIVEWORKSHEETS

Activity 2

1 Drag and drop the shaded parts to the correct percentages.

a seventy-seven percent

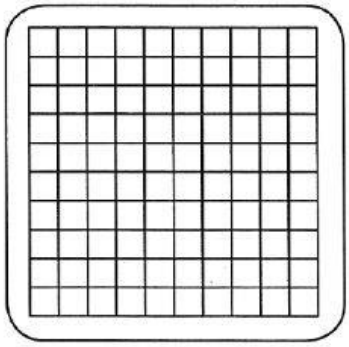

b twelve percent

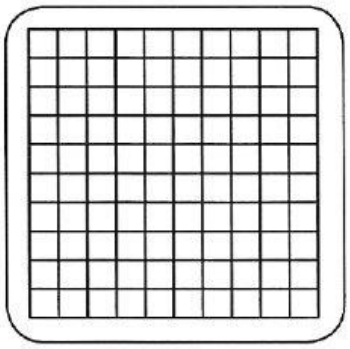

c eighty-six percent

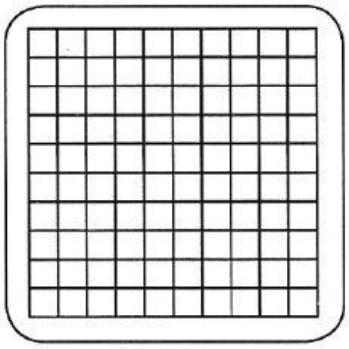

d 32%

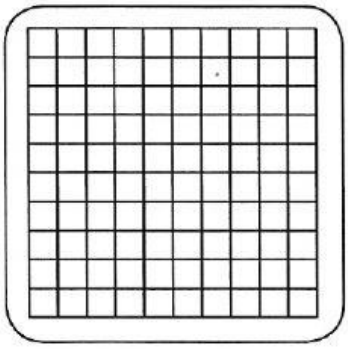

e 17%

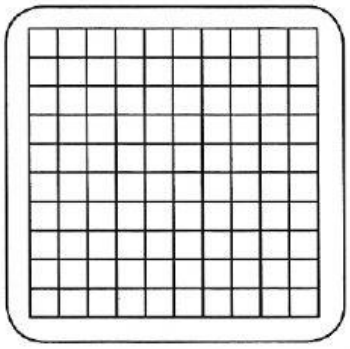

f 64%

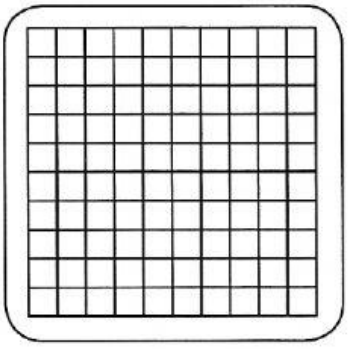

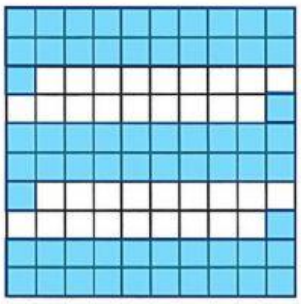

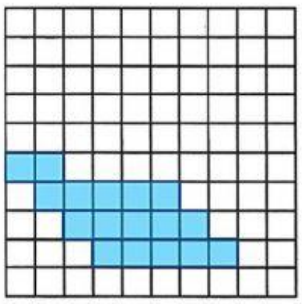

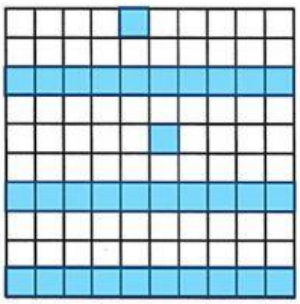

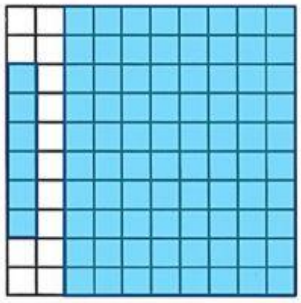

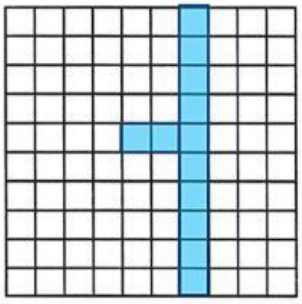

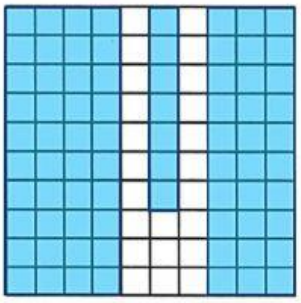

LIVEWORKSHEETS

2 Write the percentages in words and numerals.

a

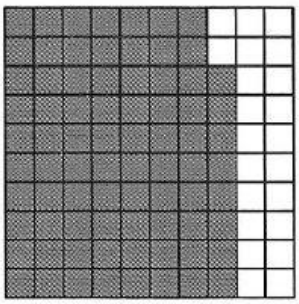

b

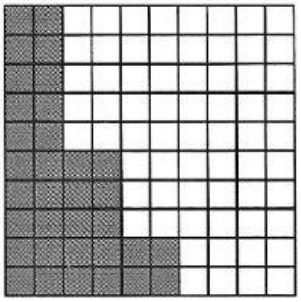

c

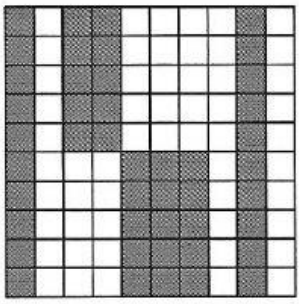

LIVEWORKSHEETS

Activity 3

1 Tick (✓) the fractions that have the same value as the percentages.

a 2% — $\frac{2}{100}$ ○ — $\frac{20}{100}$ ○ — $\frac{100}{2}$ ○

b 48% — $\frac{4}{8}$ ○ — $\frac{48}{10}$ ○ — $\frac{48}{100}$ ○

c 16% — $\frac{16}{10}$ ○ — $\frac{16}{100}$ ○ — $\frac{61}{100}$ ○

d 95% — $\frac{95}{10}$ ○ — $\frac{100}{95}$ ○ — $\frac{95}{100}$ ○

LIVEWORKSHEETS

Activity 4

1 Write the fractions and decimals for the percentages.

a

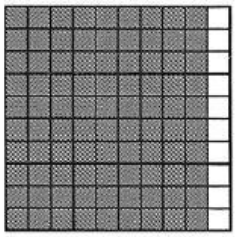

90% → $\frac{\square}{100}$ → 0.9

b

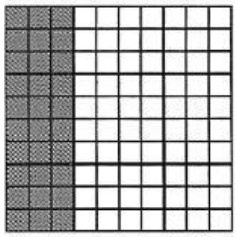

30% → $\frac{\square}{100}$ → ☐

c

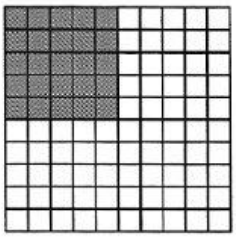

25% → $\frac{\square}{100}$ → ☐

d

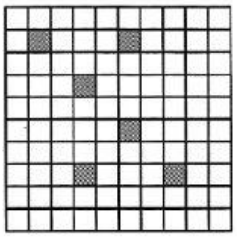

6% → ☐ → ☐

2 Select the decimals that have the same value as the percentages.

a

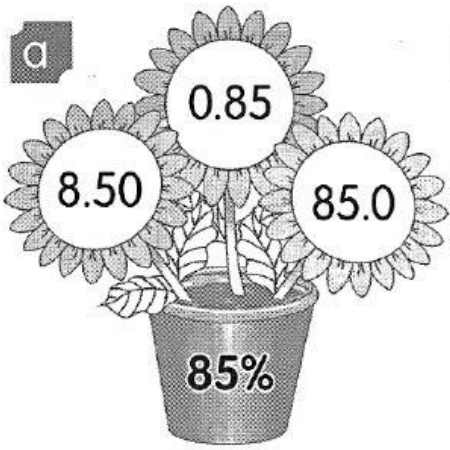

b

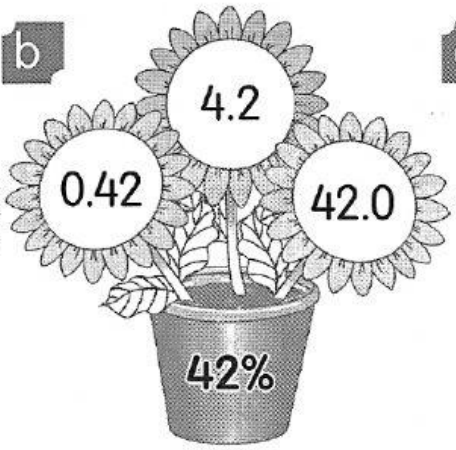

c

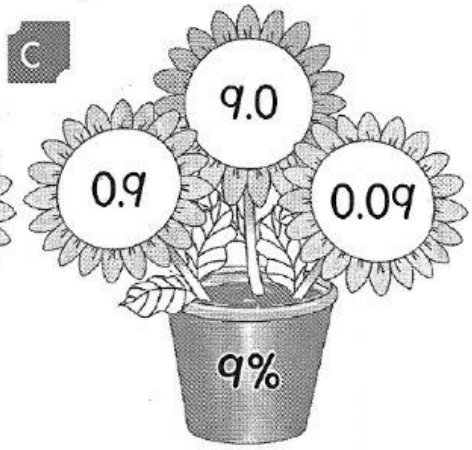

LIVEWORKSHEETS

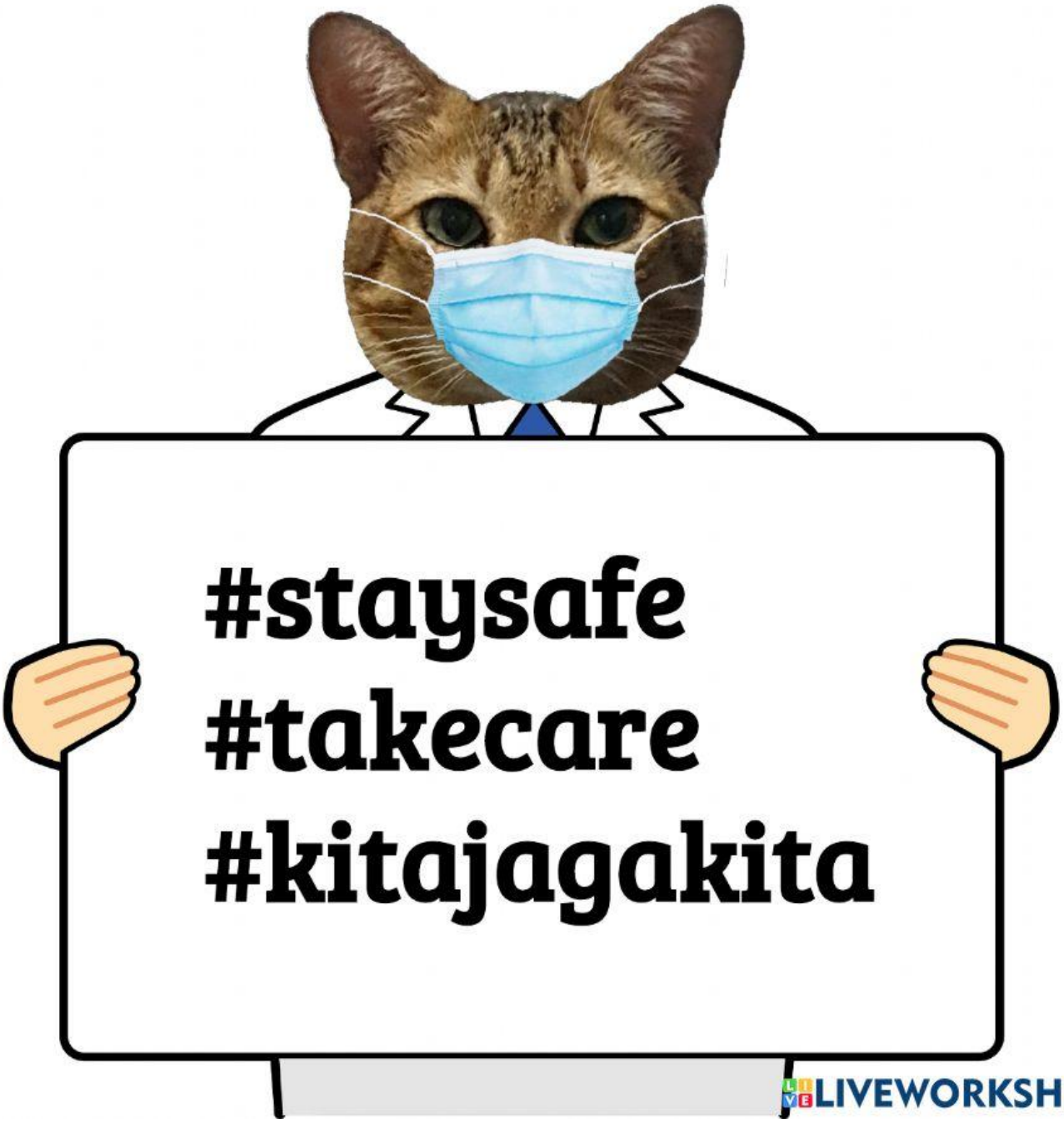

LIVEWORKSHEETS