Padankan hasil tambah haiwan berikut dengan jawapan yang betul.

1. 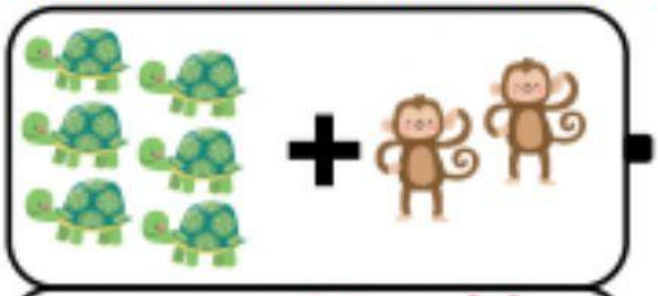

2. 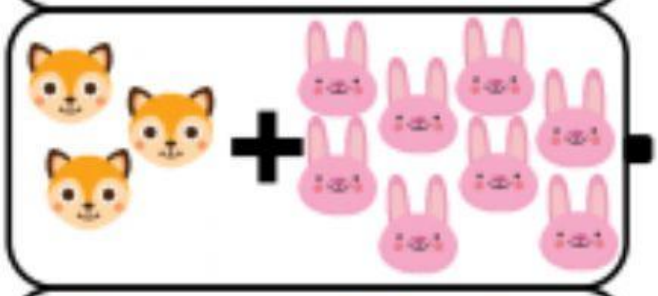

3. 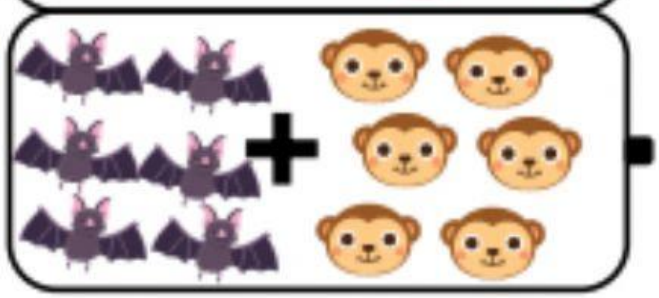

11

8

12

Kira dan tambahkan.

4. 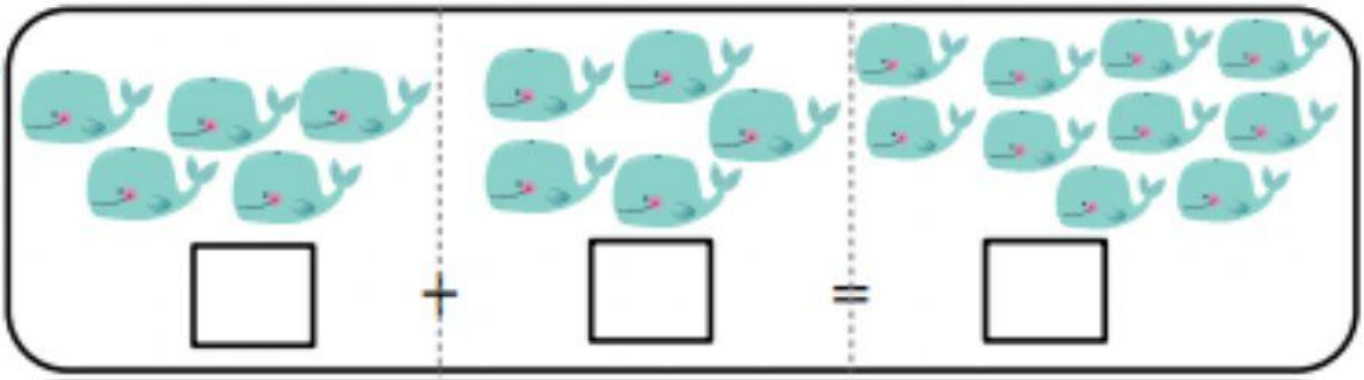

5. 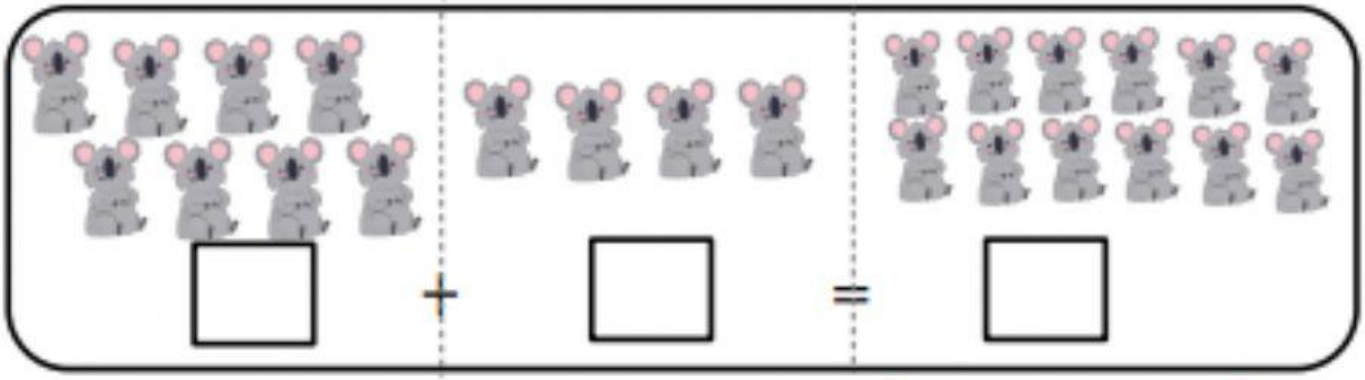

6. 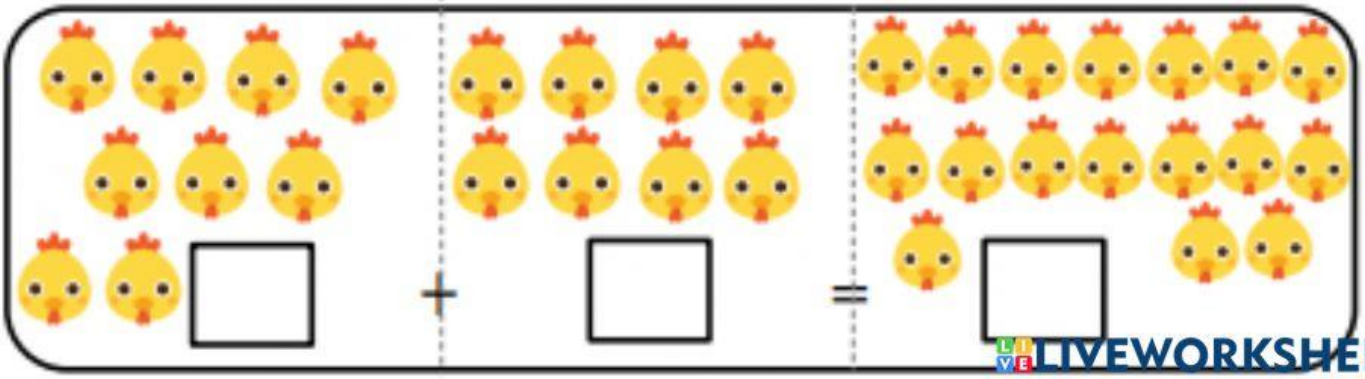

LIVEWORKSHEETS