Worksheet – 1

Volume and Surface Area

1. Match the correct value for the volume of these cuboids !

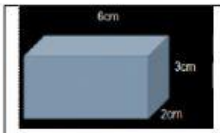	100 cm^3
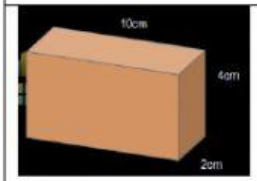	90 cm^3
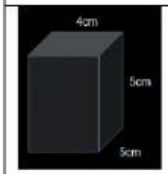	80 cm^3
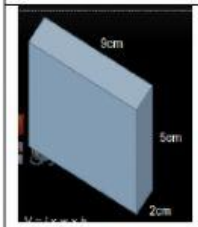	36 cm^3

2. Drag the missing length to correct the statement inside the cuboids.

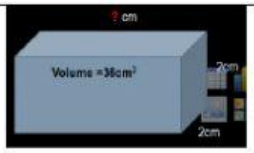	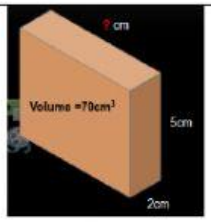
7 cm	9 cm

LIVEWORKSHEETS