**Name: _____**

**Mathematics – Tens and Ones to 100 – Review**

Look at the base ten blocks. Write the number that it shows.

a.

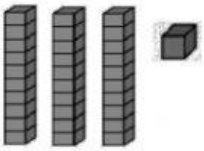

| Tens | Ones |
|---|---|
| | |

b.

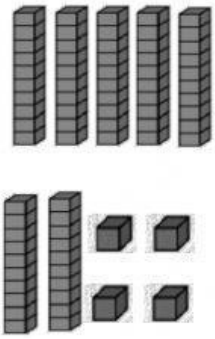

| Tens | Ones |
|---|---|
| | |

c.

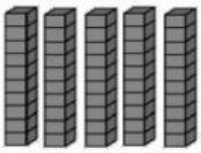

| Tens | Ones |
|---|---|
| | |

d.

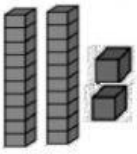

| Tens | Ones |
|---|---|
| | |

e.

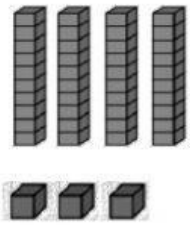

| Tens | Ones |
|---|---|
| | |

f.

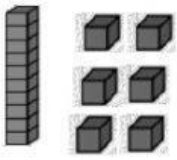

| Tens | Ones |
|---|---|
| | |

LIVEWORKSHEETS