Vernier Caliper in Millimeter.

Name:

SPSP ID:

Group:

Watch the video and then solve the below questions:

1.

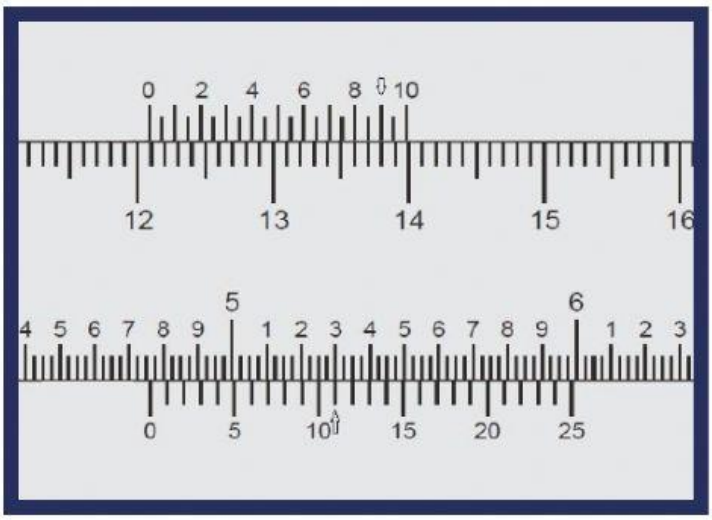

Read the measurement shown on the vernier caliper in millimeter.

mm

LIVEWORKSHEETS

2.

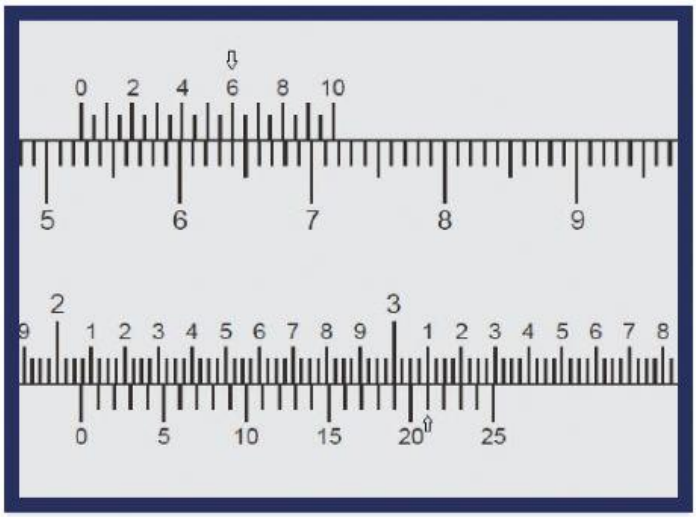

Read the measurement shown on the vernier caliper in millimeter.

mm

3.

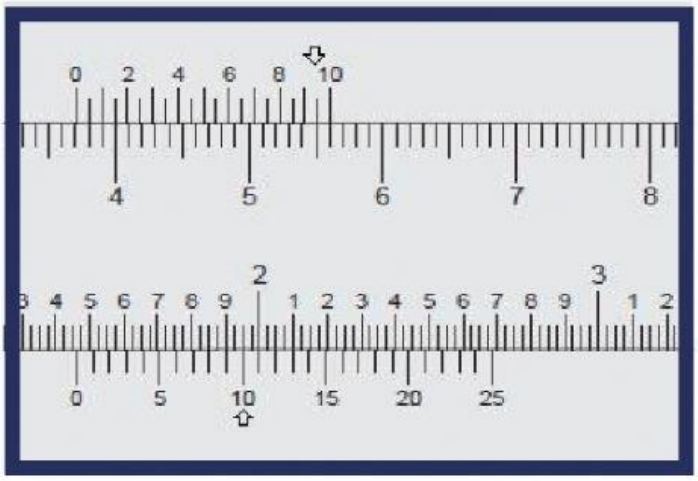

Read the measurement shown on the vernier caliper in millimeter. (4-3.2)

mm

LIVEWORKSHEETS