FIND THE VOLUME 2 (METRIC)

Find the volume of these rectangular prisms. They are not to scale!

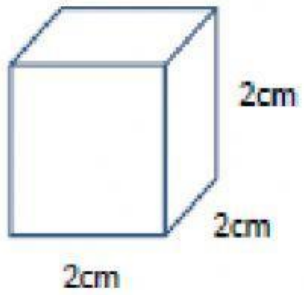	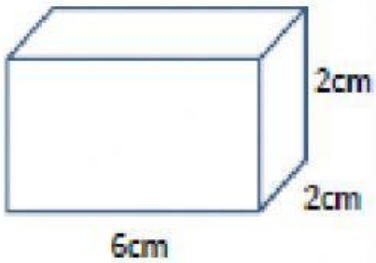	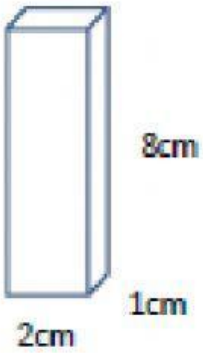
Volume = _____	Volume = _____	Volume = _____

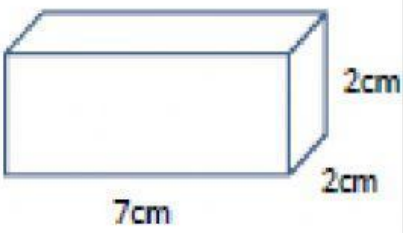	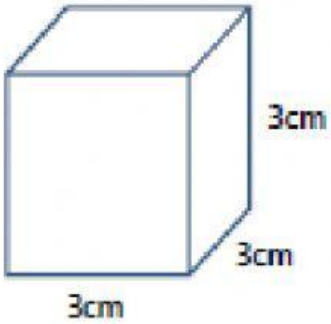	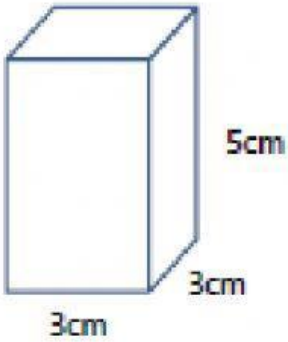
Volume = _____	Volume = _____	Volume = _____

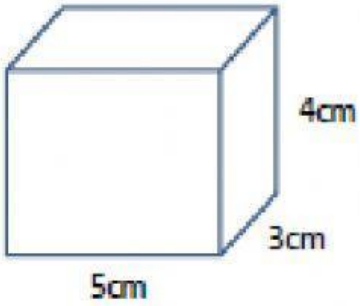	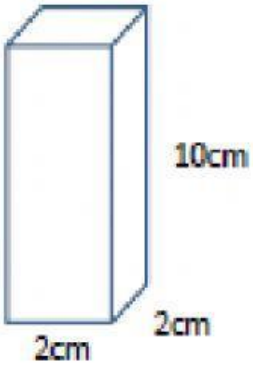	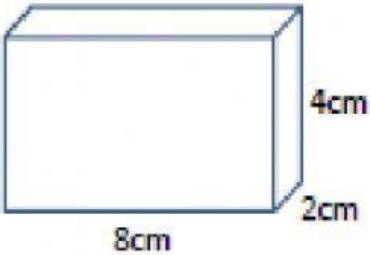
Volume = _____	Volume = _____	Volume = _____

LIVEWORKSHEETS