Comparing angles with right angles

Grade 3 Geometry Worksheet

Are the following angles are less than right angle ;greater than right angle or right angle ?

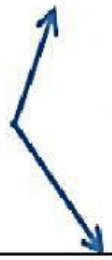	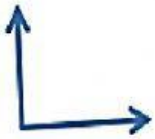	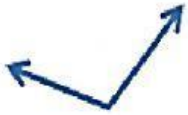	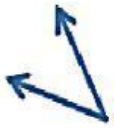
greater than right angle less than right angle	less than right angle right angle	less than right angle greater than right angle	less than right angle right angle
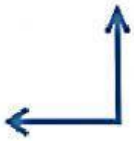	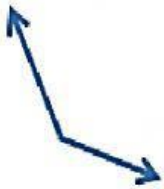	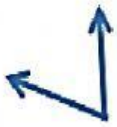	
greater than right angle right angle	right angle greater than right angle	less than right angle greater than right angle	

LIVEWORKSHEETS